



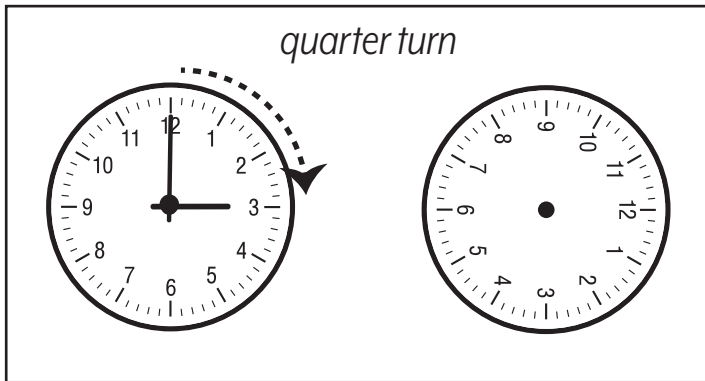


# Turning and Flipping

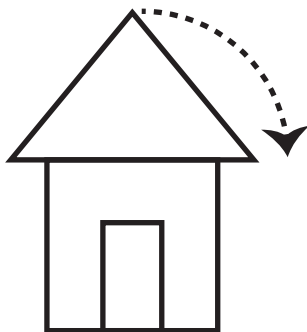


adult guided activity

1) Draw the time on the clock after it has been turned.



2) Draw what the house will look like after a quarter turn?



3) Draw the time on the clock after it has been flipped.

