# Mass

Name: _____

**Measuring mass in grams and kilograms.**

***These are the masses we used to measure objects on the balancing scales.***

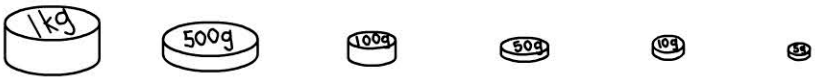


**1kg** **500g** **100g** **50g** **10g** **5g**

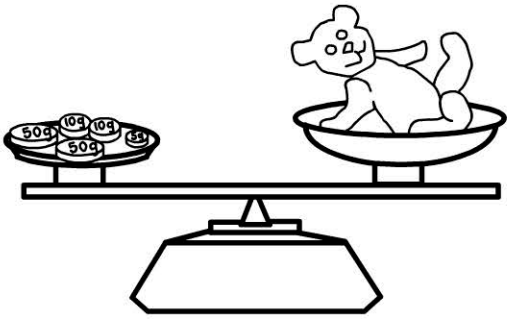


The teddy bear weighs _____ g

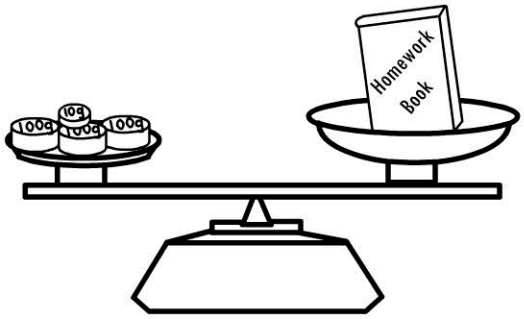


The book weighs _____ g

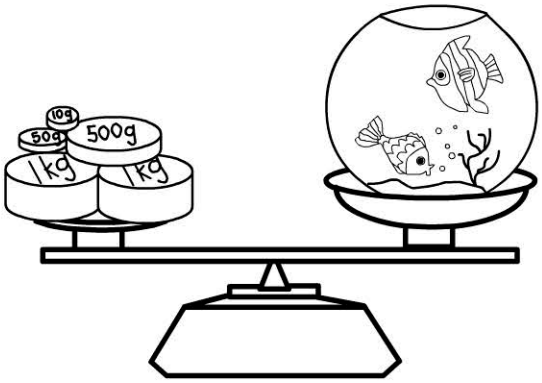


The fishtank weighs _____ g

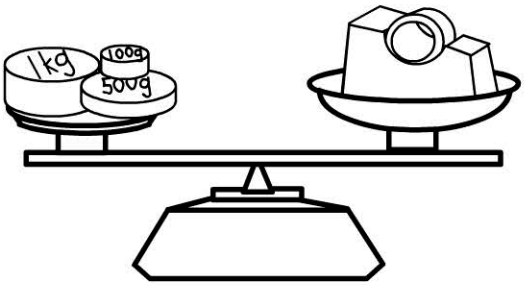


The tape dispenser weighs _____ g

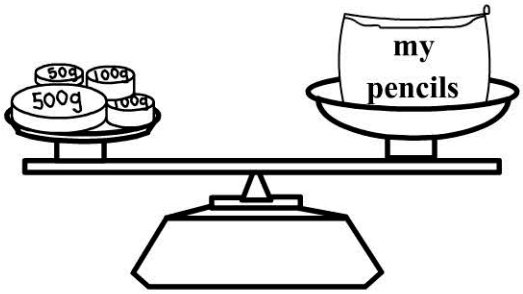


The pencilcase weighs _____ g

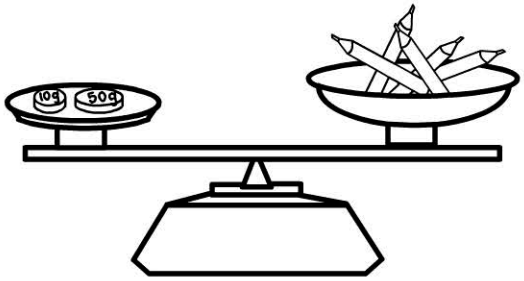


The pencils weighs _____ g

Copyright 2013 © Studyladder