Name:

4 x multiplication facts

Date:

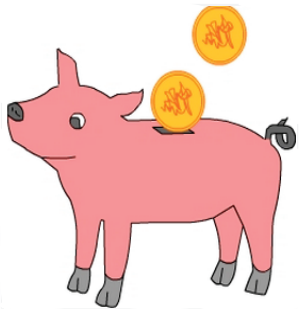

1 Heidi saved $4 per week. How much did she save in 8 weeks?

A:

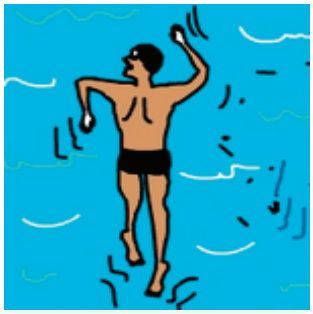

2 Sam swam 4 km each day. What is the total distance he swam in 7 days?

A:

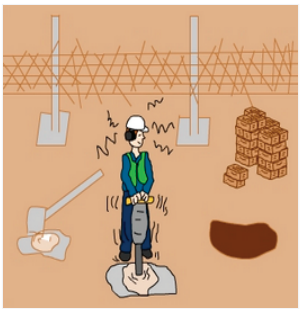

3 Theo worked for 4 hours a day for an entire week (Mon-Sun). How many hours did he work in the week?

A:

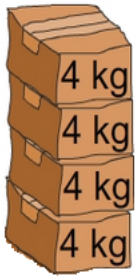

4 Four, 4 kg boxes are stacked on top of one another as shown in the picture. What is the total weight of the stack?

A:

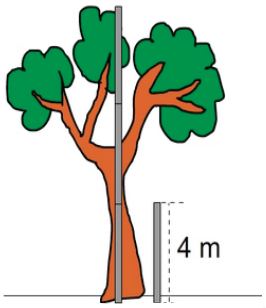

5 Three, 4 m poles placed end to end are the same height as the tree. What is the height of the tree?

A:

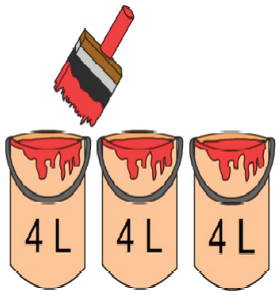

6 Each tin contains 4 L of paint. How much paint in 3 tins?

A:

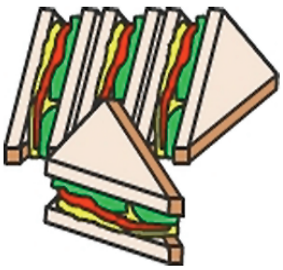

7 If 9 sandwiches are cut into quarters. How many quarters are there altogether?

A:

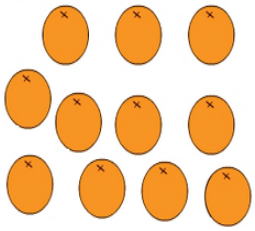

8 Andrew cut 11 oranges into quarters. How many quarters does Andrew have altogether?

A:

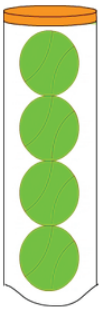

9 Each tin contains 4 balls. A tennis school bought 9 tins of balls. How many balls did the tennis school buy?

A:

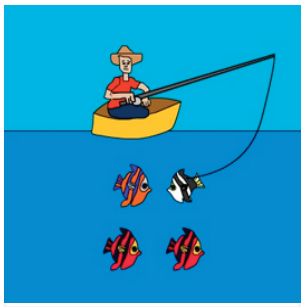

10 Jed caught 4 fish every hour for 7 hours. How many fish did he catch?

A:

COPYRIGHT STUDYLADDER