Name:

Division of a large number by a one digit number Activity 2

Date:

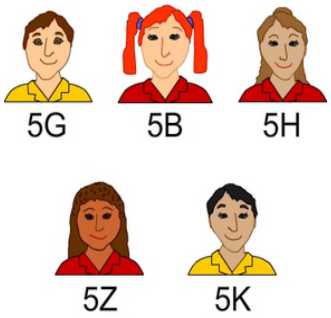

1 There are 130 students going into grade 5. Five classes with an equal number of students in each class. How many students in each class.

A:

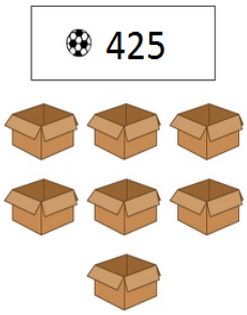

2 There are 425 balls. If you try to share an equal number of balls between each box there will be some left over. How many balls will be left over?

A:

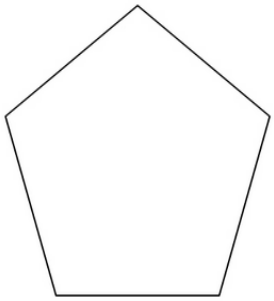

3 A pentagon is a 5 sided shape.
How many pentagons can be made using 232 sticks and how many sticks are left over.

A:

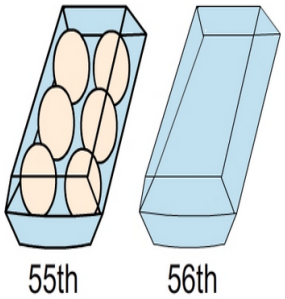

4 334 eggs are put into 55 half dozen cartons. the remainder are placed in the 56th carton. How many are placed in the 56th carton.

A:

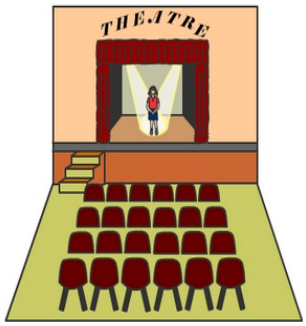

5 Each of the 8 shows of the school concert are sold out. If 3704 tickets sold for the 8 performances, how many tickets were available for each performance?

A:

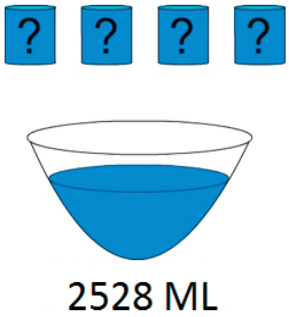

6 4 full glasses of water are poured into a bowl. The amount of water in the bowl is 2528 mL. How much water can each glass hold when full?

A:

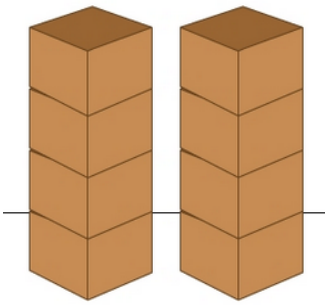

7 The combined weight of 8 boxed, identical items is 752 kg. What's the weight of each box?

A:

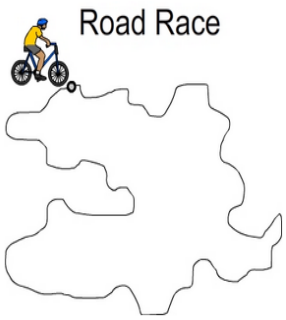

8 The cyclist completed 8 laps of the course riding a total distance of 496 km. How long is each lap?

A:

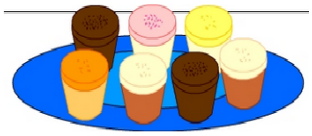

9 455 cupcakes for the fundraiser need to be placed seven per plate. If all the cupcakes need to be placed, how many plates are needed?

A:

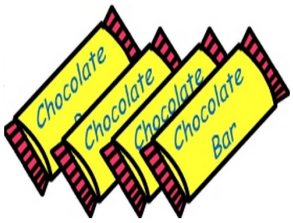

10 Share 527chocolate bars between 8 classes. How many chocolate bars left over?

A:

COPYRIGHT STUDYLADDER