Name:

Multiplication facts: Activity 2

Date:

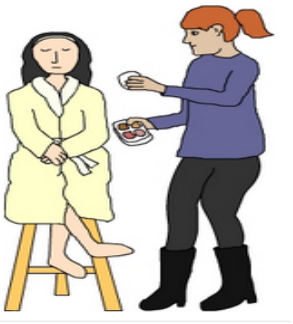

1 Casey worked 8 hours a day for a week (Mon-Sun). How many hours did she work in the week?

A:

2 Calculate the question shown.

6^2 means 6 x 6 = 36

7^2 means 7 x 7 = 49

8^2 means 8 x 8 = 64

Calculate: 9^2 =

A:

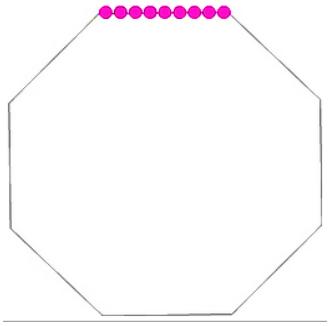

3 Sally wants to place 9 counters on each side of an octagon (8 sided shape). How many counters will Sally need?

A:

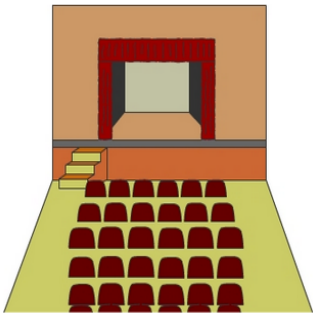

4 In the theatre shown there are only 11 rows of 6 seats. What is the maximum number of people that the theatre can seat?

A:

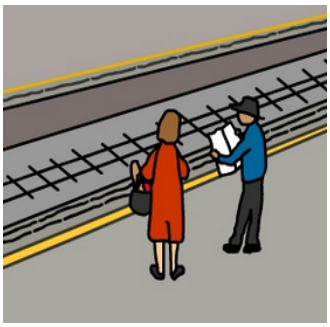

5 Trains only run for 8 hours a day. In each hour 5 trains stop at Clarne Station. How many trains stop at Clarne station each day?

A:

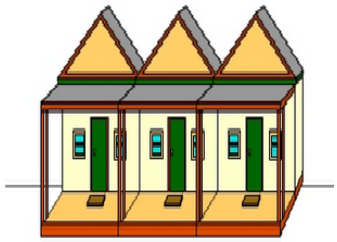

6 There are 7 people in each of 3 cabins. How many people in total, in the 3 cabins?

A:

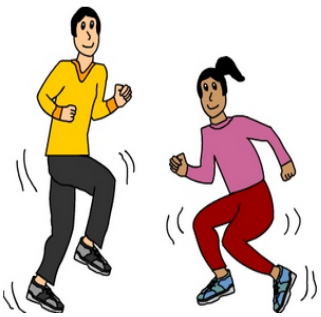

7 Five judges each award Sam and Dianne a score of 8 out of 10 for their dance. What is Sam and Dianne's total score out of 50.

A:

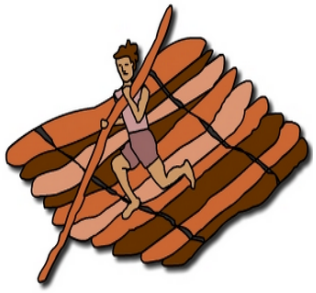

8 9 logs are used to make each raft. How many logs are used to make 4 rafts?

A:

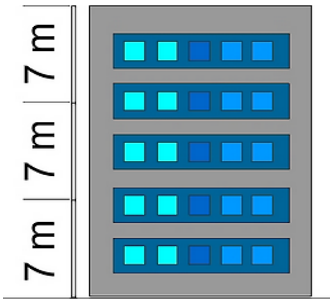

9 Three 7 m poles placed end to end are the same height as a five storey building. How tall is the five storey building?

A:

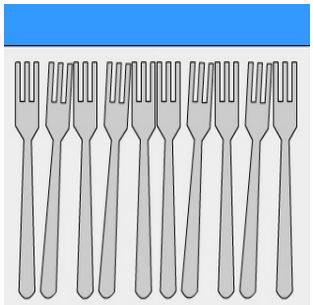

10 For the school picnic Mrs Thompson bought 10 packets of forks. If each packet contains 10 forks, how many forks did Mrs Thompson buy?

A:

COPYRIGHT STUDYLADDER