Counting by 2s

Name:

Date:

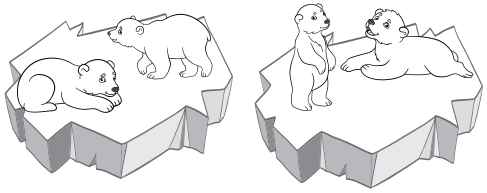

= ☐

Each iceberg has two polar bear cubs.
How many polar bears are in each row of icebergs?
Count by twos.

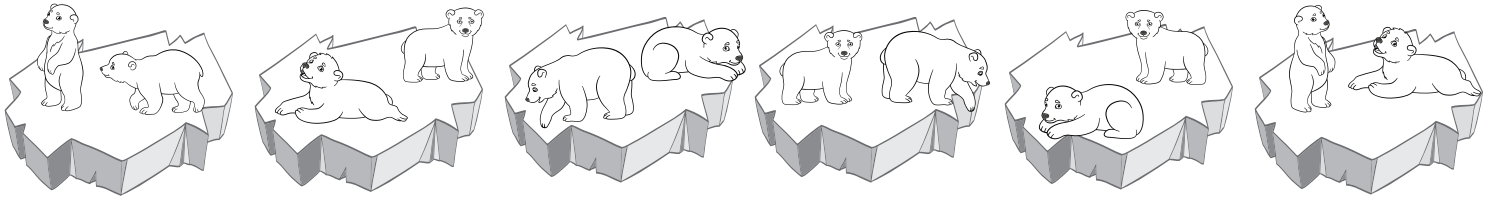

= ☐

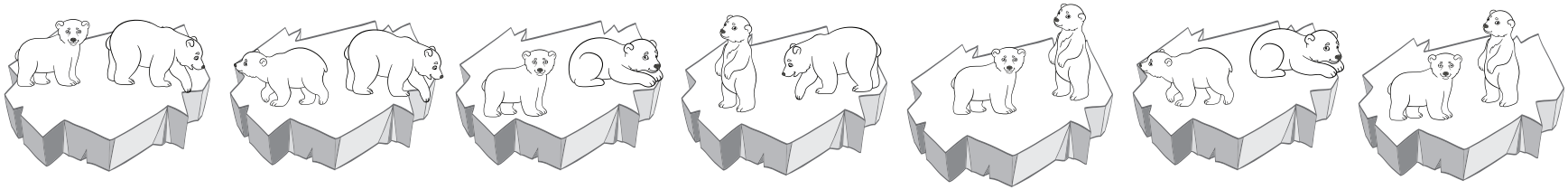

= ☐

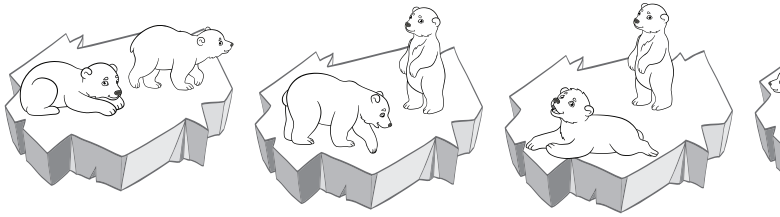

= ☐

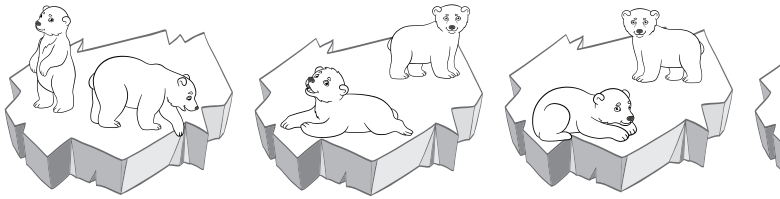

= ☐

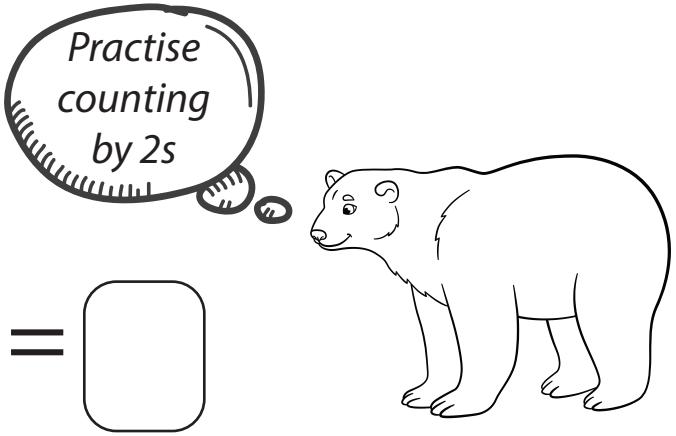

COPYRIGHT STUDYLADDER