Name: _____

1)

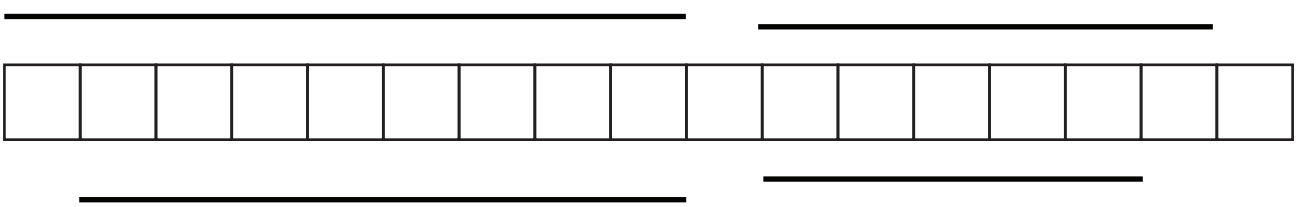

Circle the line that is the same length as eight squares.

2)

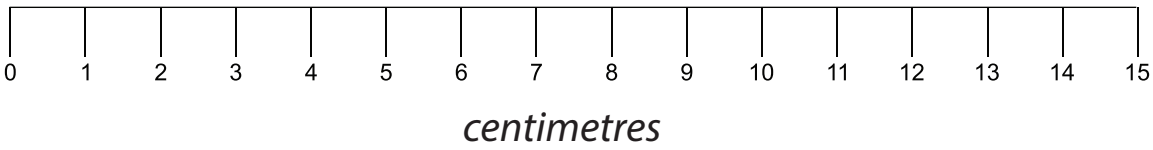

Sam drew a line. How long is Sam's line?

Sam's line is _____ centimetres long.

3)

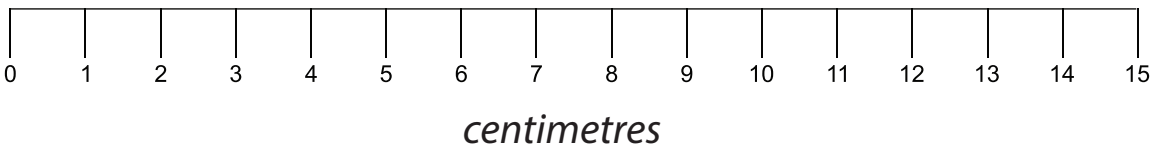

Sally drew a line. How long is Sally's line?

Sally's line is _____ centimetres long.

4)

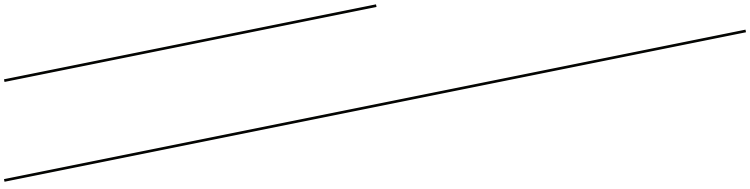

The shorter line is five centimetres long. About how long is the longer line?

The longer line is about _____ centimetres long.

COPYRIGHT STUDYLADDER

Name: _____

5)

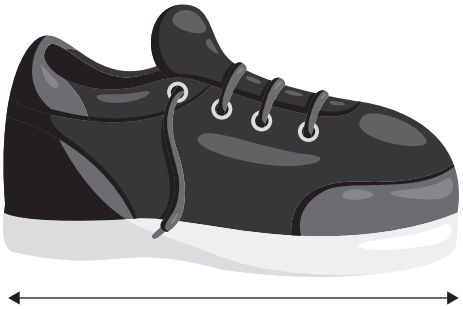

Which is the closest in length to a real shoe?

- 5 cm
- 10 cm
- 20 cm
- 50 cm

6)

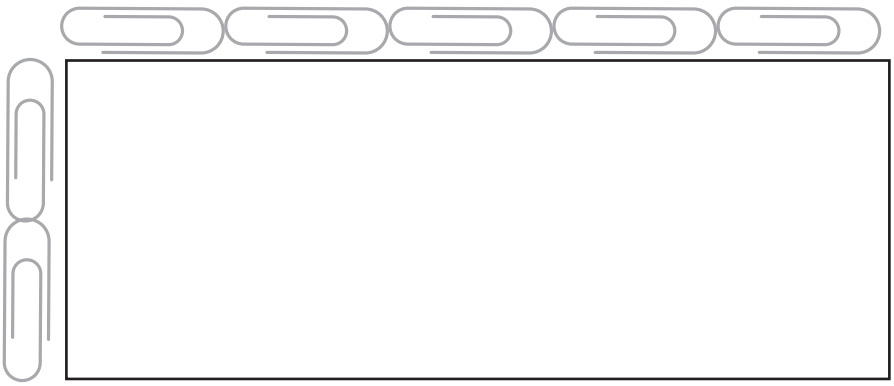

Fred is using paperclips to measure the piece of paper.
What is the total length of all four sides?

- 7 paperclips
- 10 paperclips
- 12 paperclips
- 14 paperclips

7)

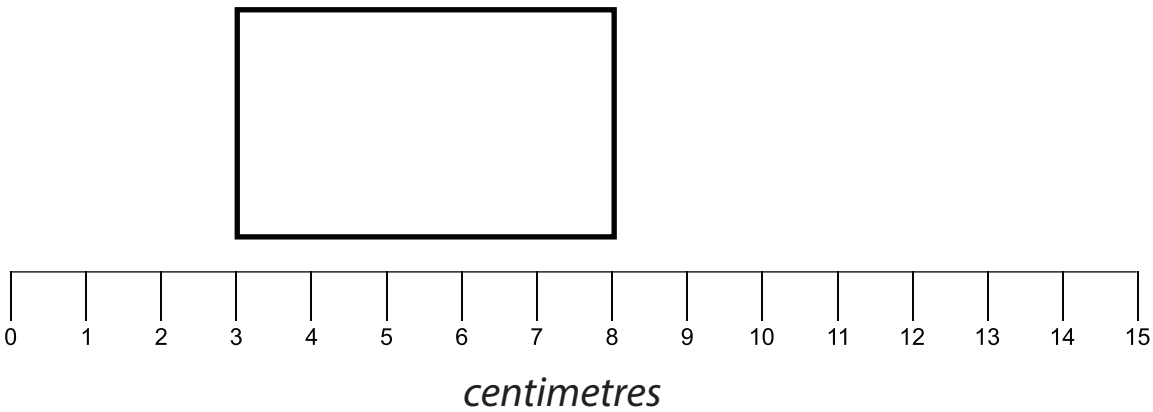

Kim made a rectangle using a piece of string. How long is the piece of string?

The piece of string is _____ centimetres long.

COPYRIGHT STUDYLADDER

Name: _____

8) *About how tall is an adult?*

- ◯ Less than 1 metre tall
- ◯ Between 1 and 2 metres tall
- ◯ Between 2 and 3 metres tall
- ◯ More than 3 metres tall

9) *What is the length of an average size car?*

- ◯ 1 metre
- ◯ 2 metres
- ◯ 5 metres
- ◯ 12 metres

10)

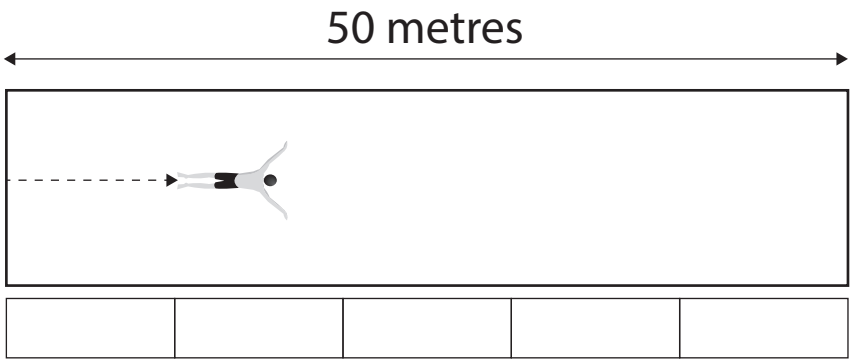

The pool is 50 metres long.

About how far has the swimmer swum so far? _____ *metres*

11) *A rope is 20 metres long.*
Sue cuts the rope into two pieces. One piece is 4 metres longer than the other.
How long are the two pieces of rope?

The pieces of rope are _____ *and* _____ *metres long.*

COPYRIGHT STUDYLADDER